Name: _____ Date: _____ Time: _____

Boomtown Evolution

Directions: Read Lesson 24, Section 4 on pages 476-477. The life and death of a mining town generally followed a pattern. Using the images as a guide, in five steps, explain how a boomtown evolved from mineral discovery to abandonment. Answer in complete sentences. Use your own words.

Images	**Steps**	**Event**
Au Ag	Step 1	
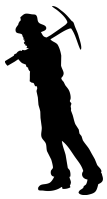	Step 2	
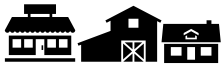	Step 3	
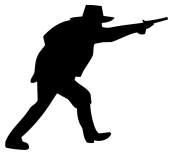	Step 4	
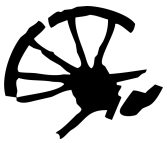	Step 5	